Developments

Basic Objects

Question 1

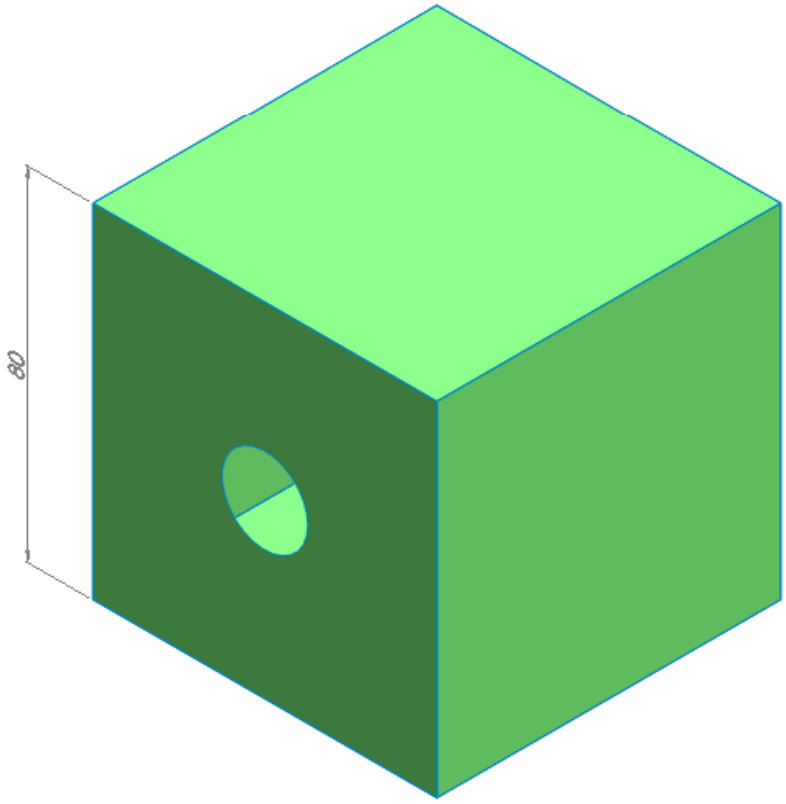

- Create a development of the cube below showing the fold lines and the hole which is located in the centre of the front face.
- Edge of 80mm
- Hole Diameter 20mm

Question 2

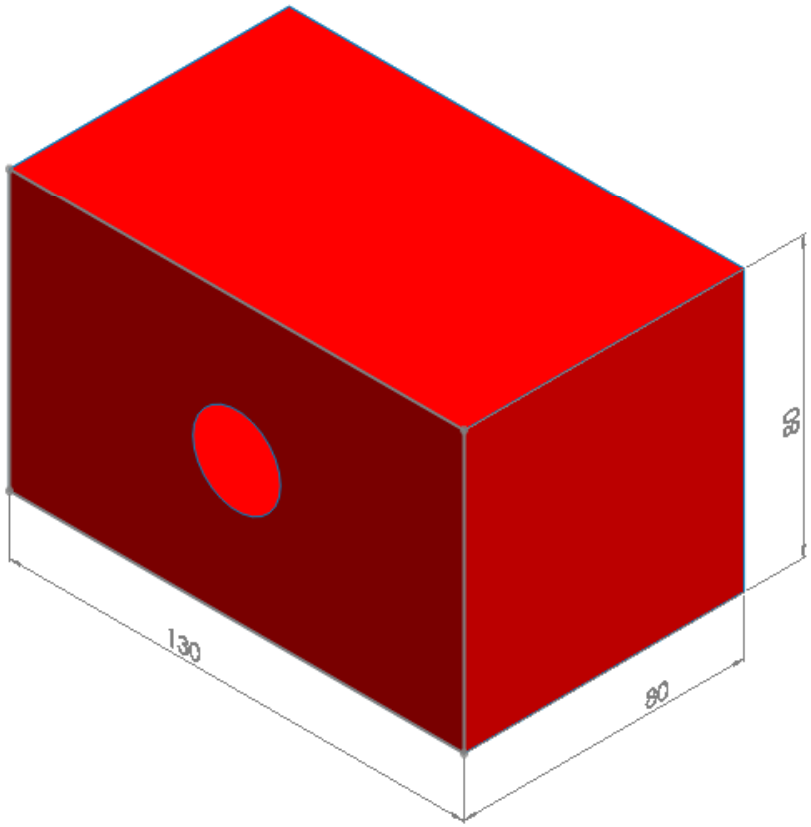

- Draw the orthographic views of this object and then create a development of the object, displaying fold lines and the hole.
  The hole is located in the centre of the surface.